kinder math skills

Telling Time To The Hour

Task Cards and Recording Sheets

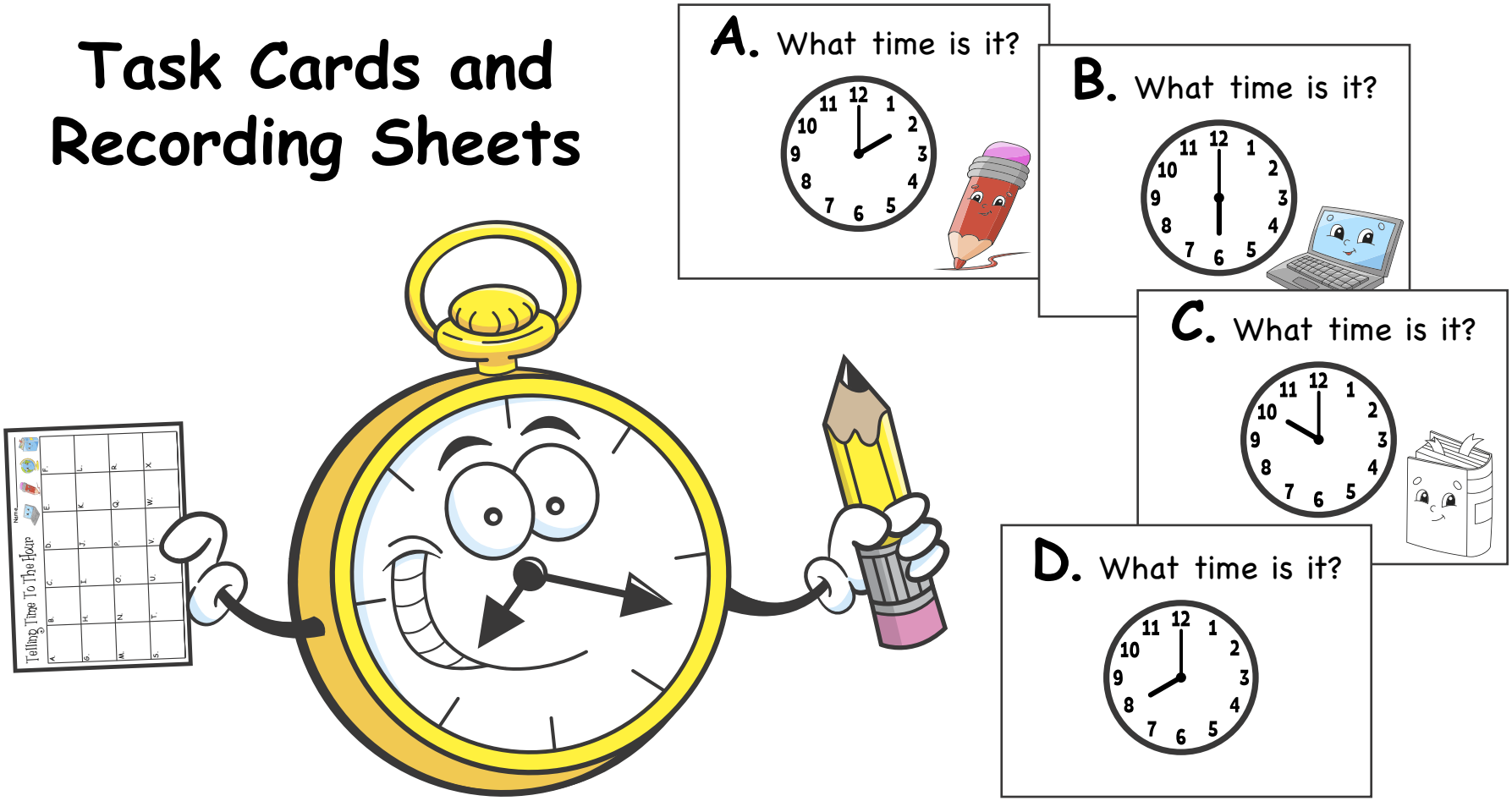

Caring For Classrooms ©

About this product

In this pack there are 3 versions so you can pick the one that best fits your needs.

- Color
- Black and White
- Anytime - Pages without images that can be used anytime.

Tips:
These cards can be used in many ways. You can play a whole class scoot game to review a concept. You could also use them for extra practice at your small group table.

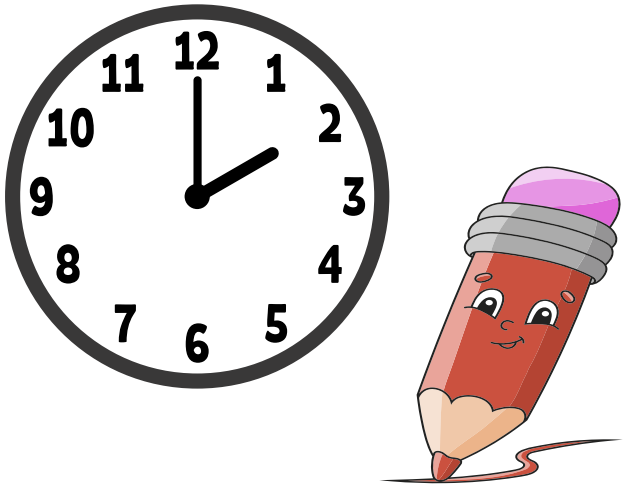

A. What time is it?

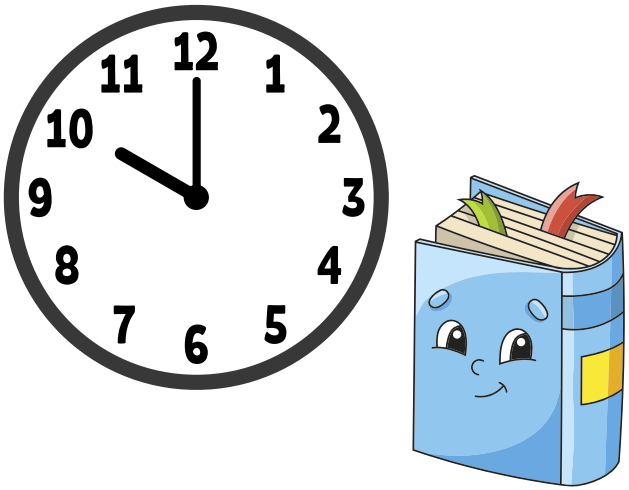

B. What time is it?

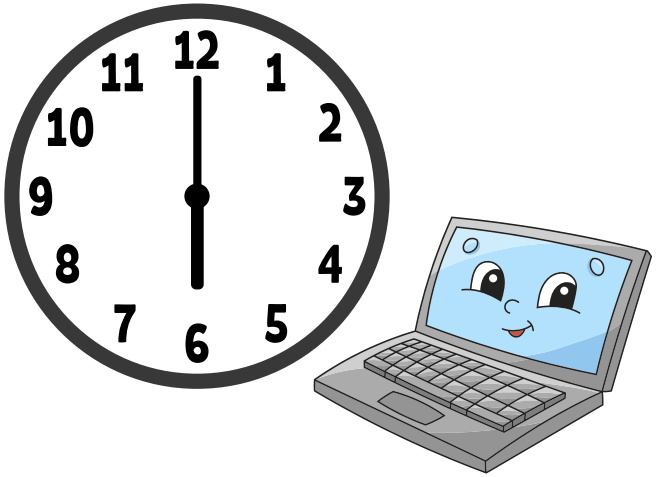

C. What time is it?

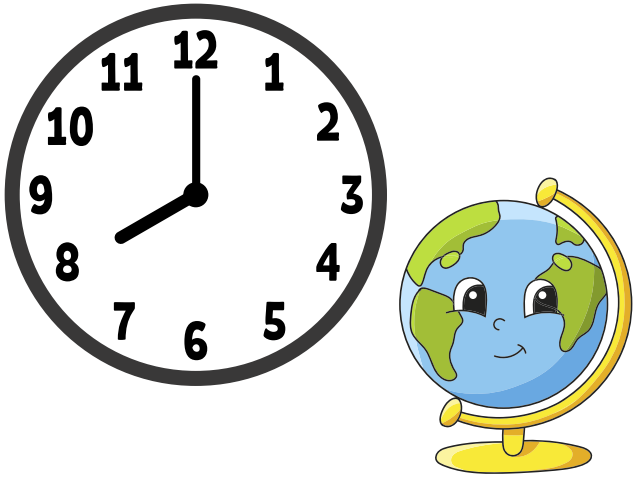

D. What time is it?

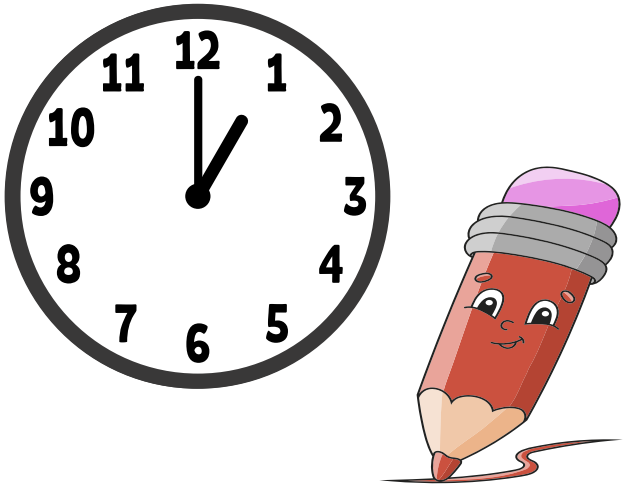

E. What time is it?

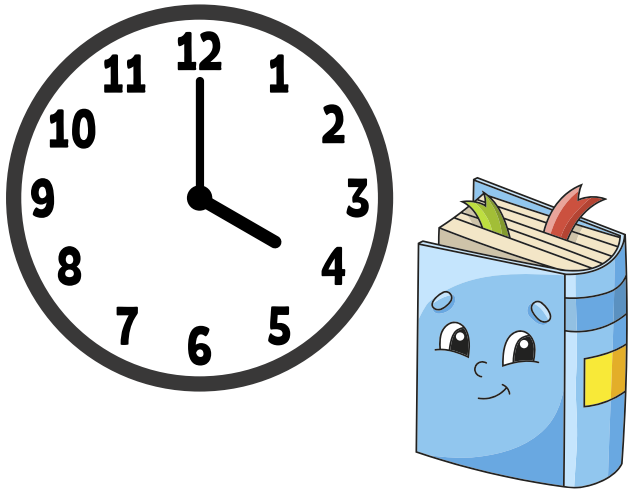

F. What time is it?

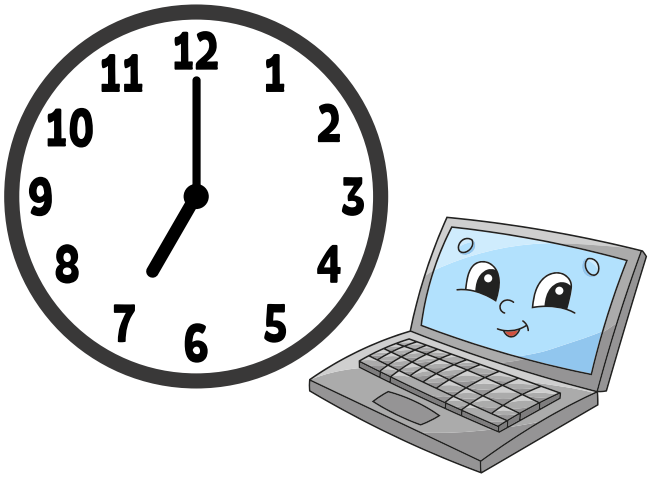

G. What time is it?

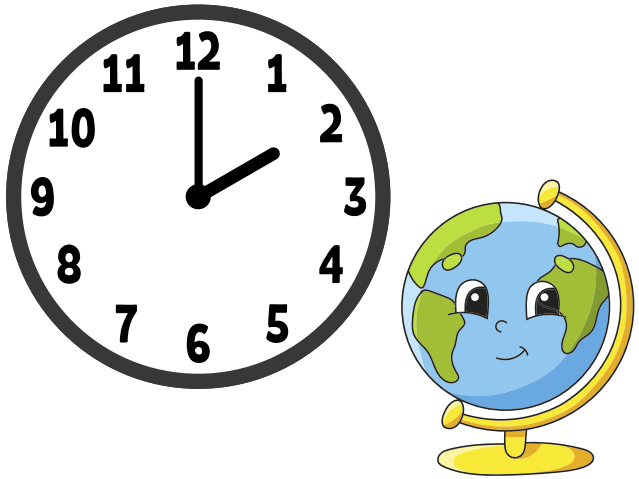

H. What time is it?

I.

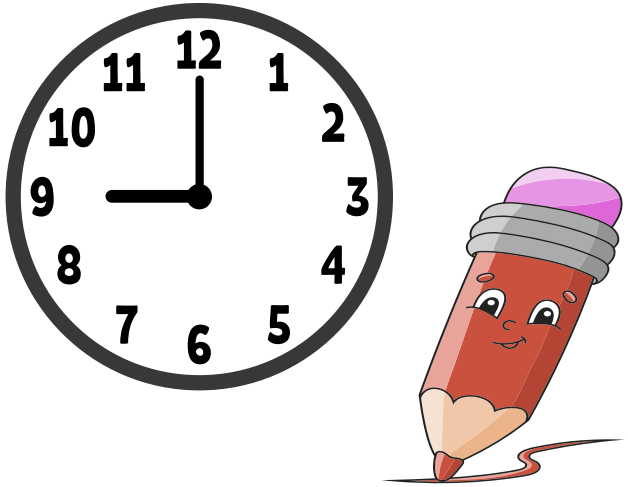

What time is it?

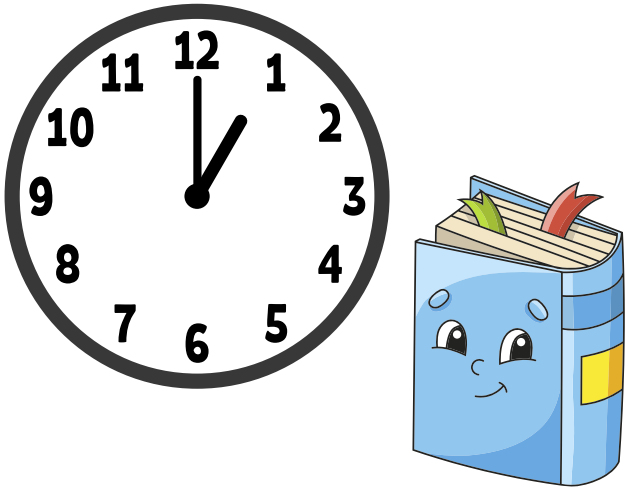

J. What time is it?

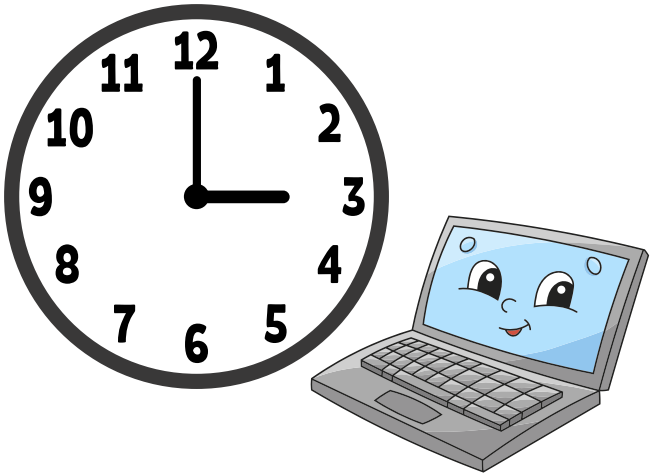

K. What time is it?

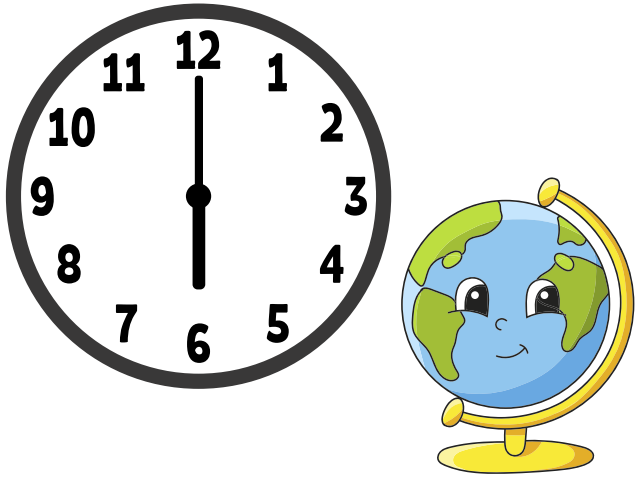

L. What time is it?

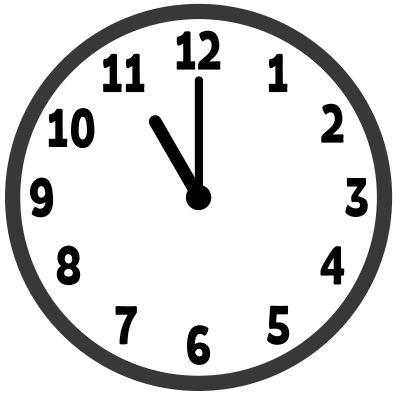

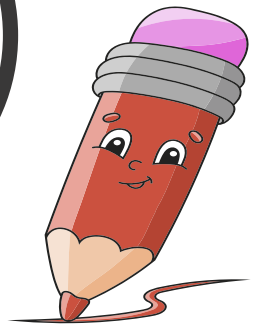

M. What time is it?

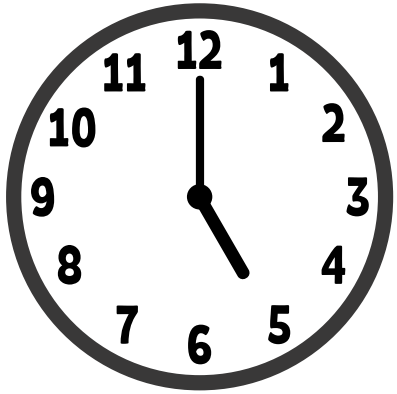

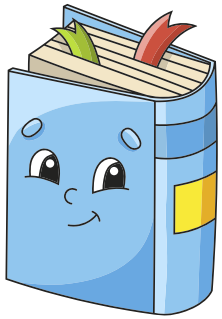

N. What time is it?

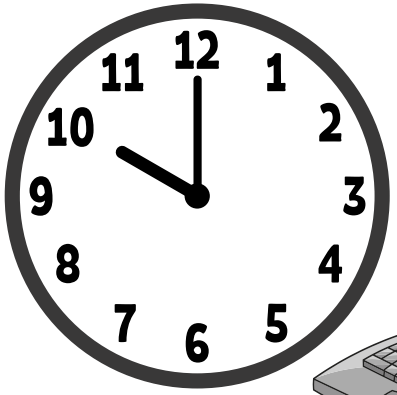

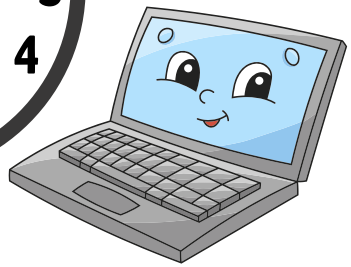

O. What time is it?

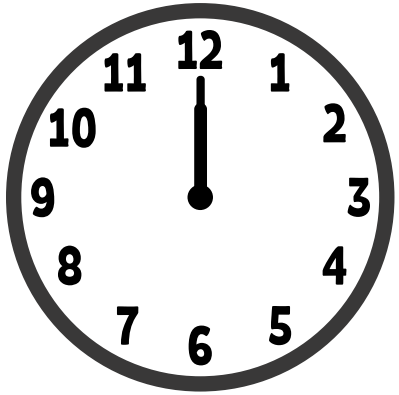

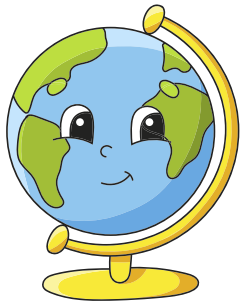

P. What time is it?

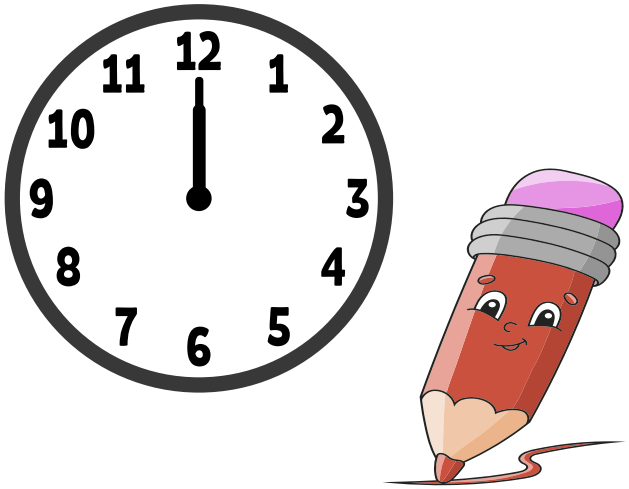

Q. What time is it?

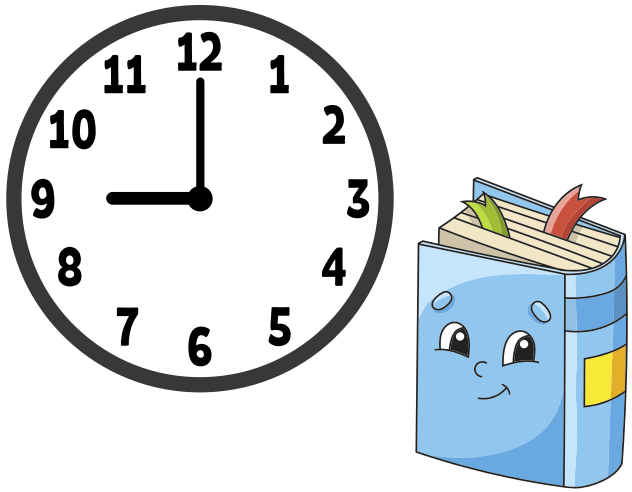

R. What time is it?

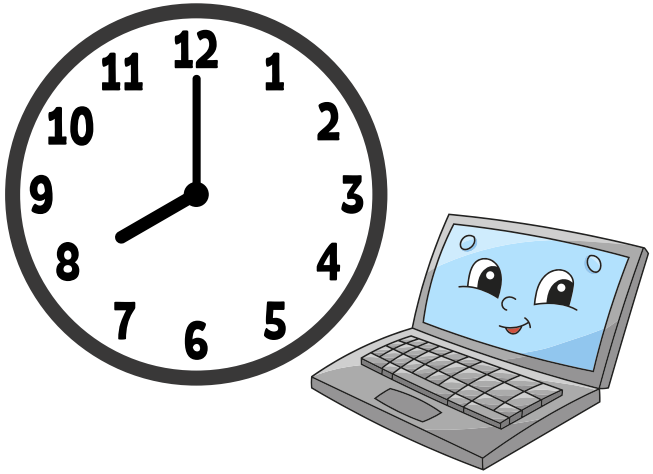

S. What time is it?

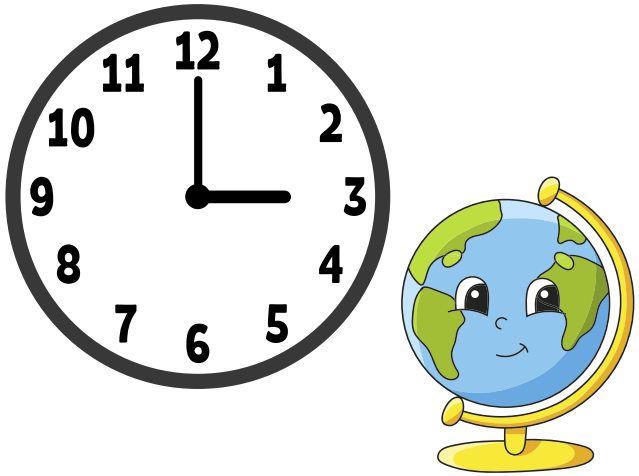

T. What time is it?

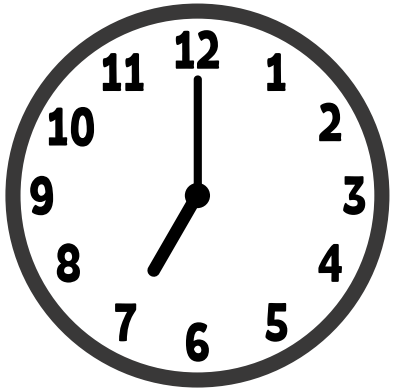

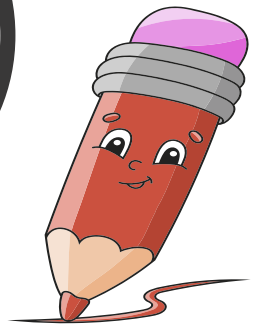

U. What time is it?

V.

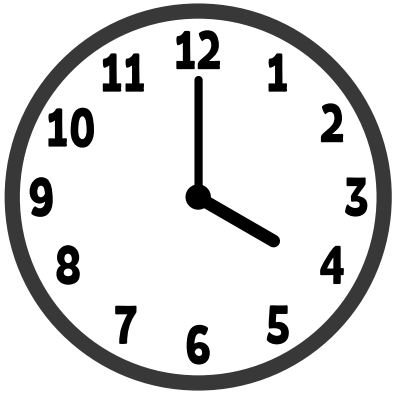

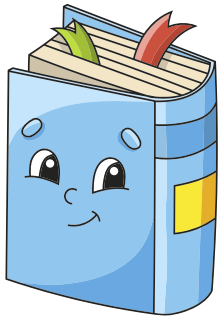

What time is it?

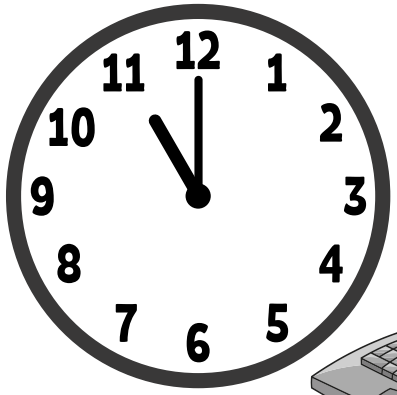

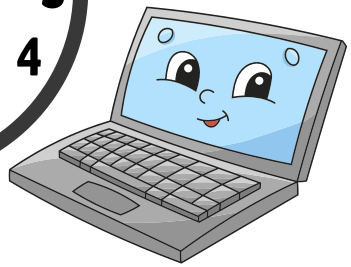

W. What time is it?

X.

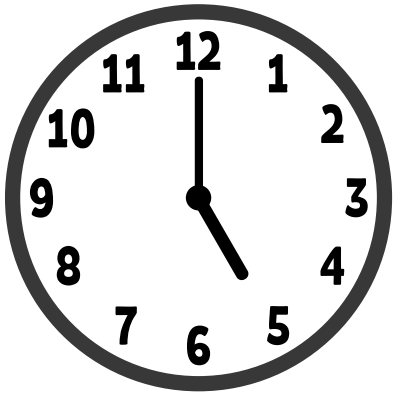

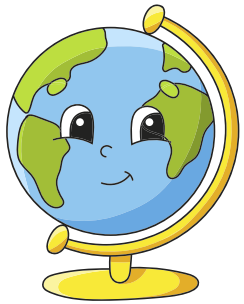

What time is it?

Telling Time To The Hour

Name_____

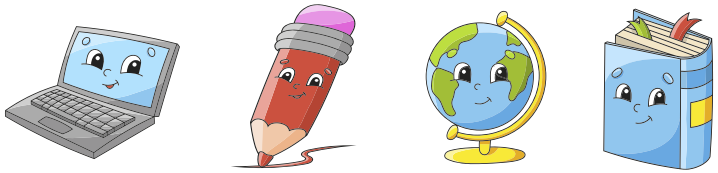

A. 2:00	B. 10:00	C. 6:00	D. 8:00	E. 1:00	F. 4:00
G. 7:00	H. 2:00	I. 9:00	J. 1:00	K. 3:00	L. 6:00
M. 11:00	N. 5:00	O. 10:00	P. 12:00	Q. 12:00	R. 9:00
S. 8:00	T. 3:00	U. 7:00	V. 4:00	W. 11:00	X. 5:00

Telling Time To The Hour

Name_____

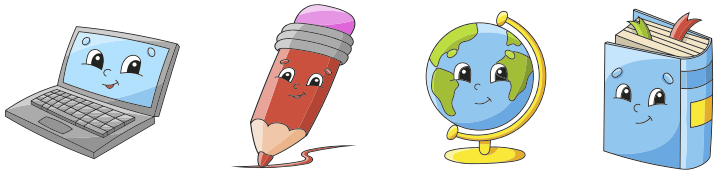

A.	B.	C.	D.	E.	F.
G.	H.	I.	J.	K.	L.
M.	N.	O.	P.	Q.	R.
S.	T.	U.	V.	W.	X.

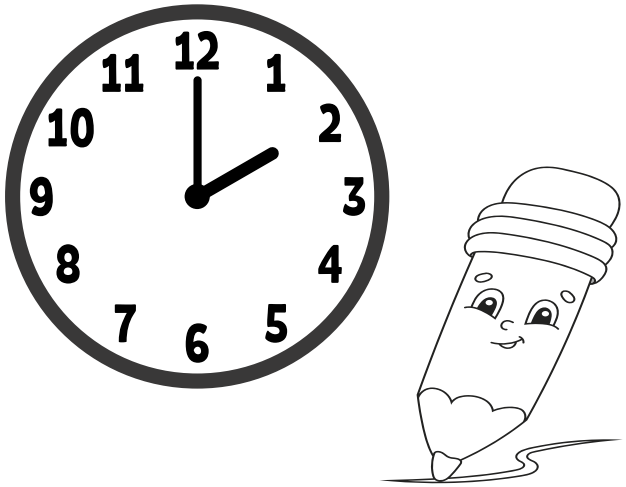

A. What time is it?

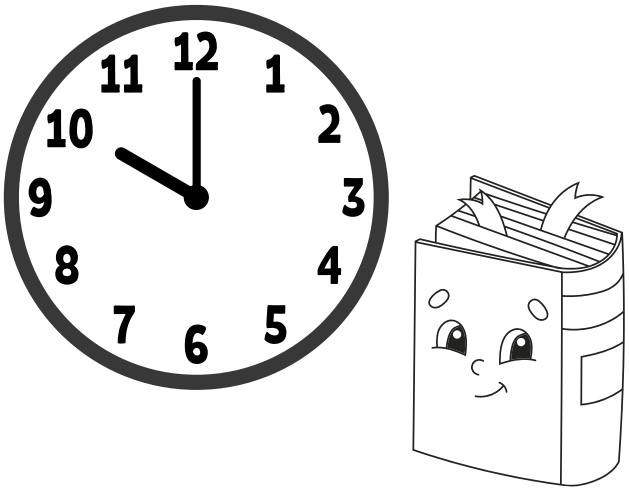

B. What time is it?

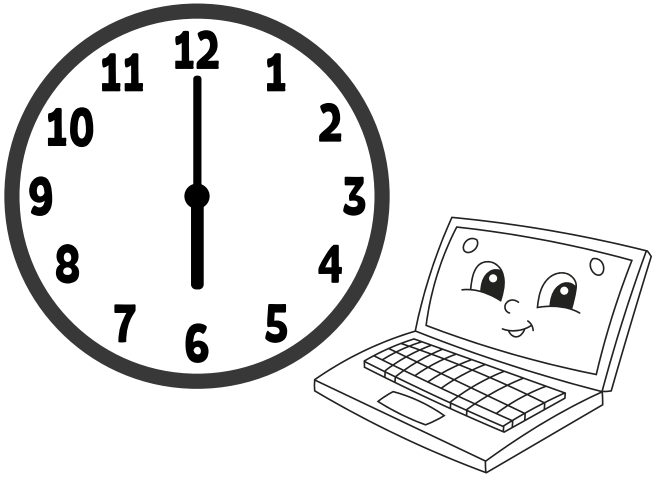

C. What time is it?

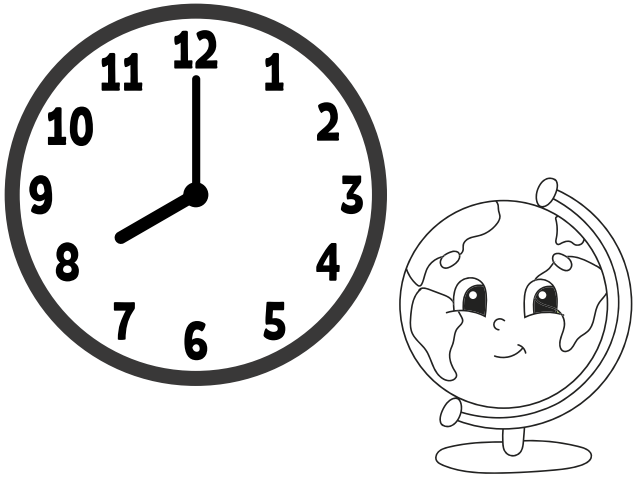

D. What time is it?

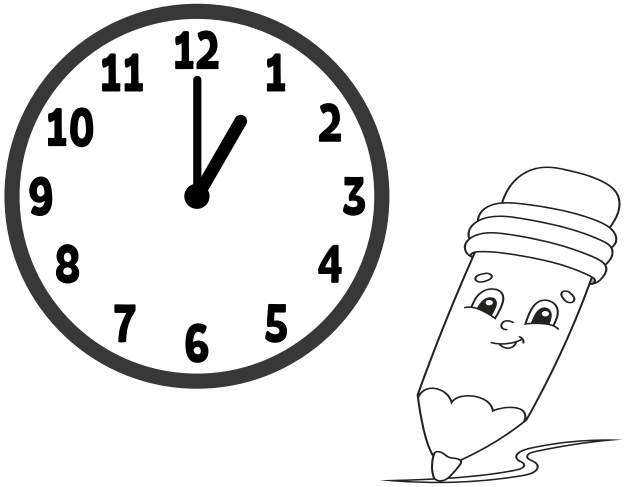

E. What time is it?

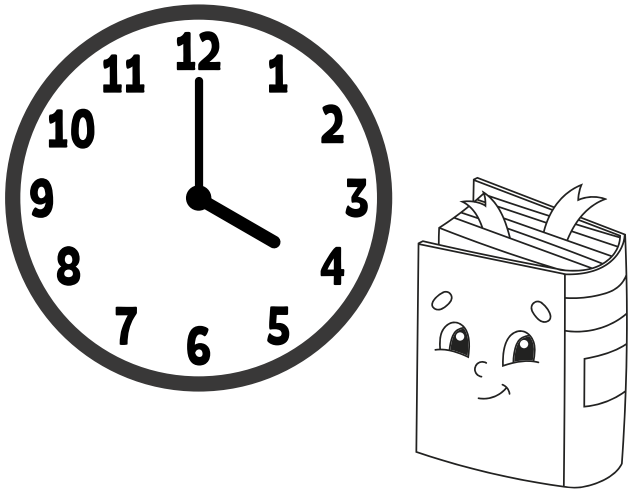

F. What time is it?

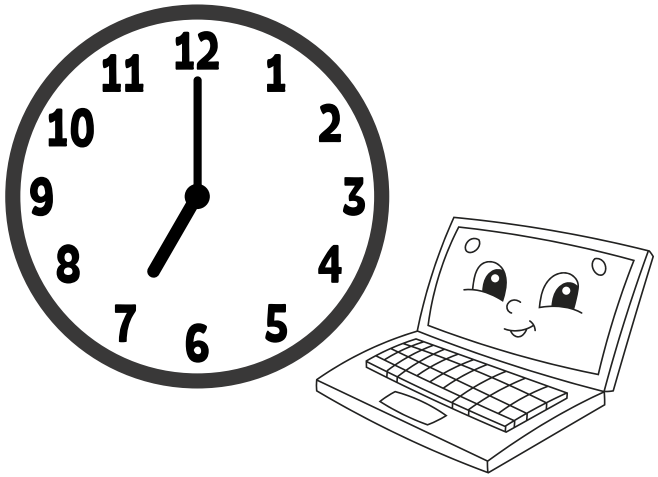

G. What time is it?

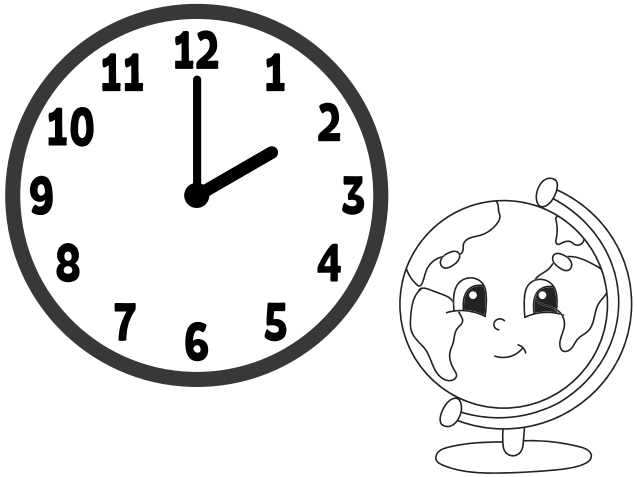

H. What time is it?

I.

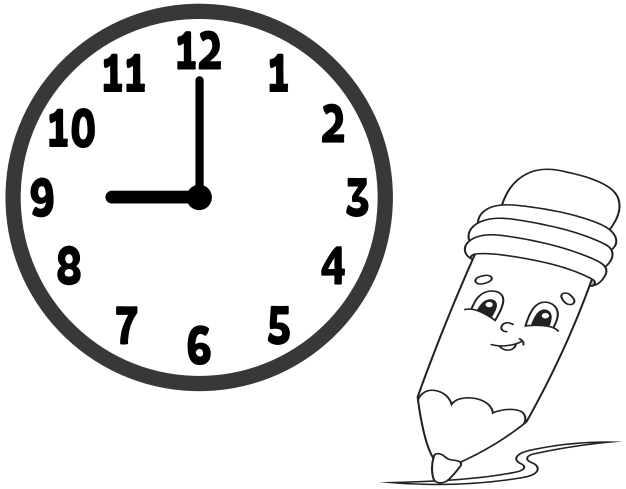

What time is it?

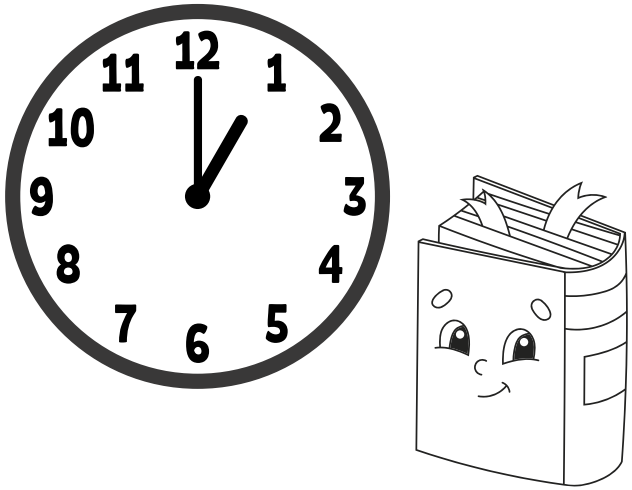

J. What time is it?

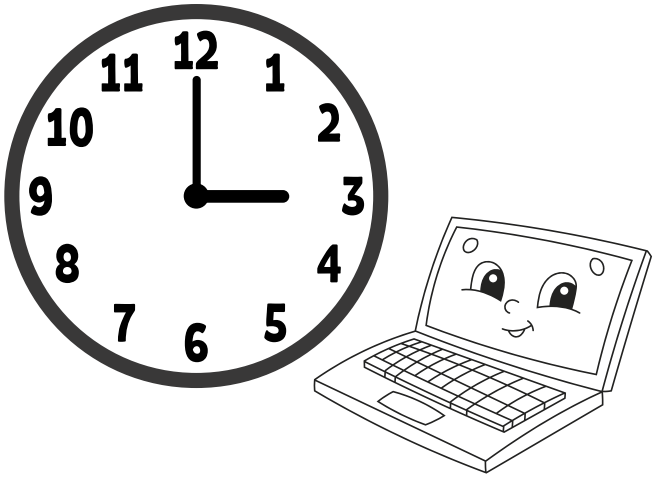

K. What time is it?

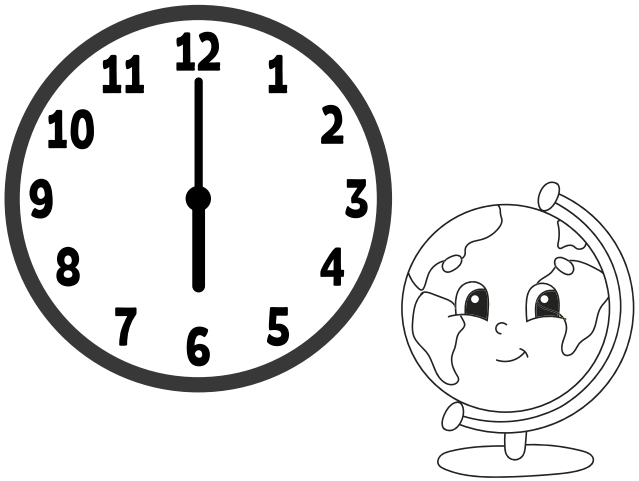

L. What time is it?

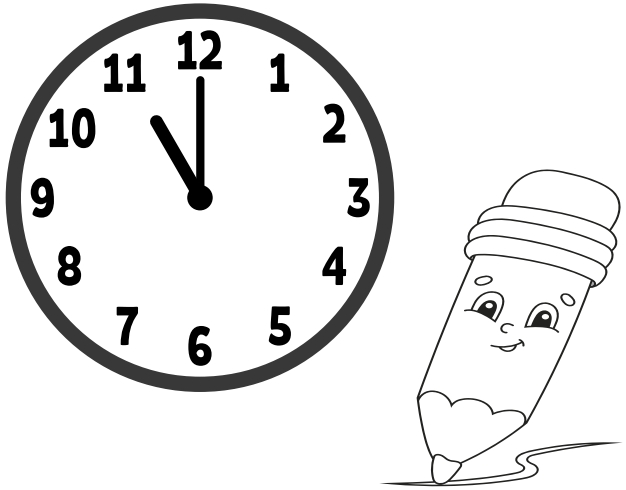

M. What time is it?

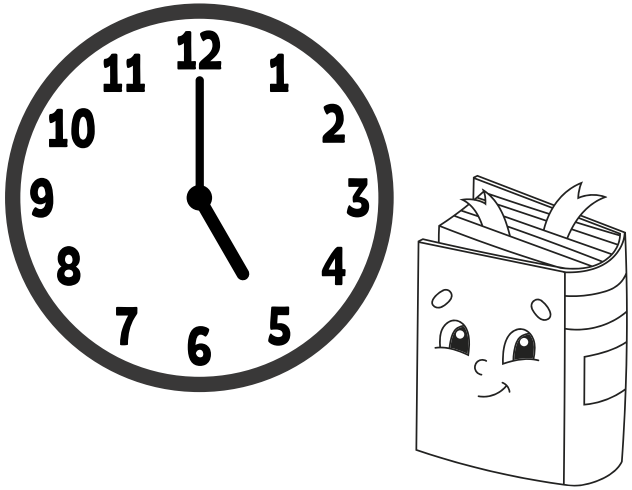

N. What time is it?

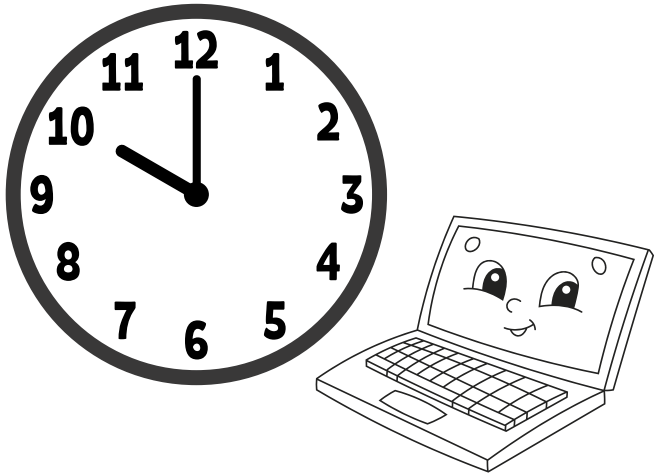

O. What time is it?

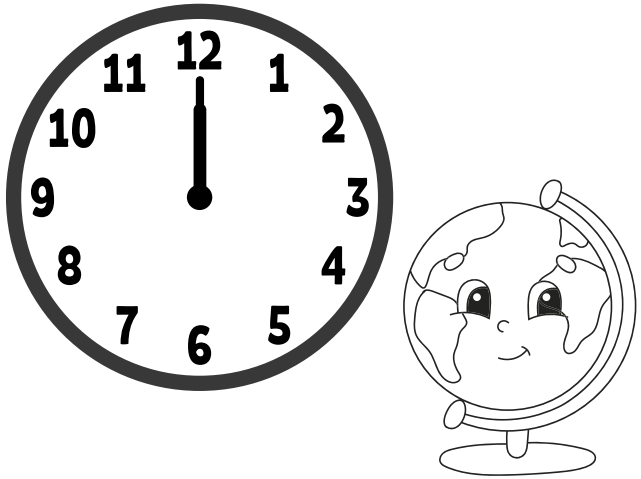

P. What time is it?

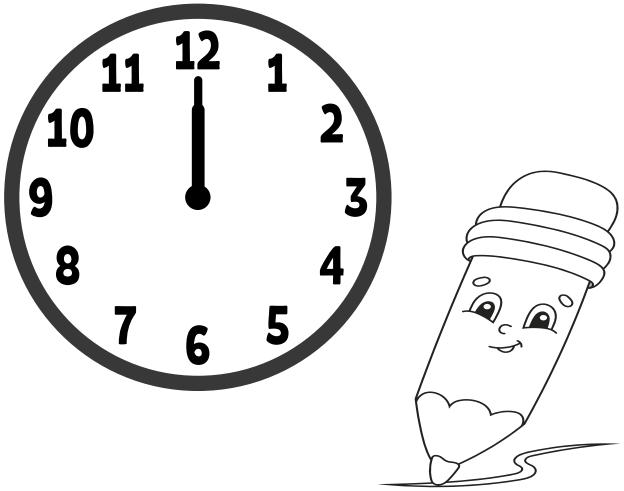

Q. What time is it?

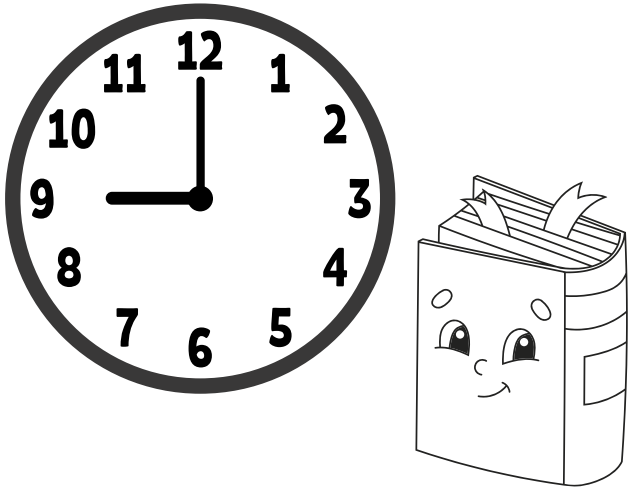

R. What time is it?

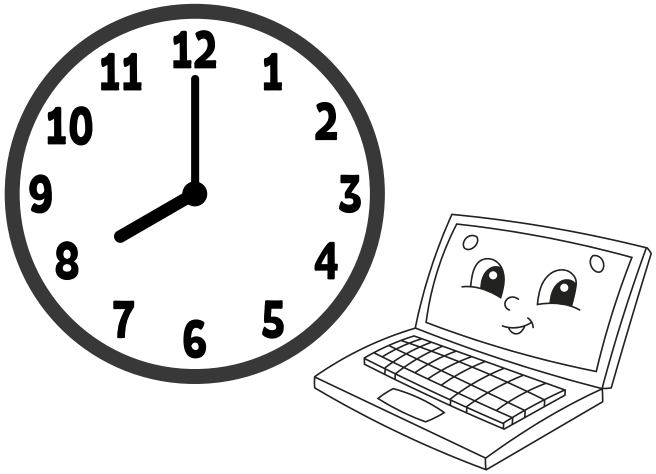

S. What time is it?

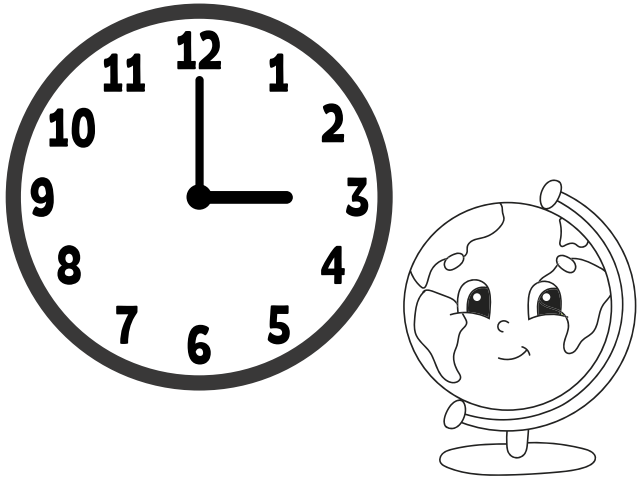

T. What time is it?

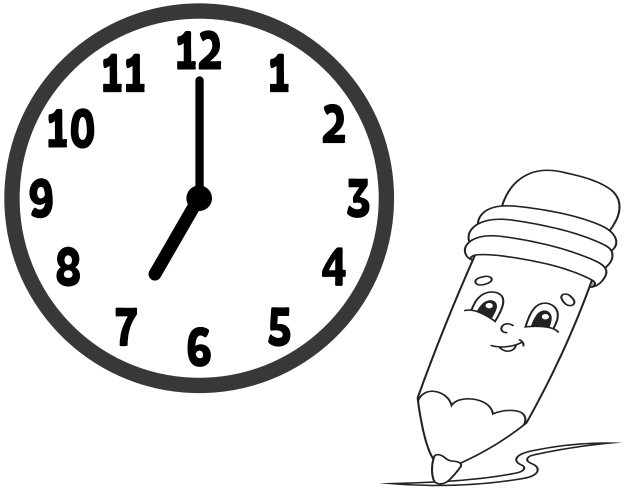

U. What time is it?

V.

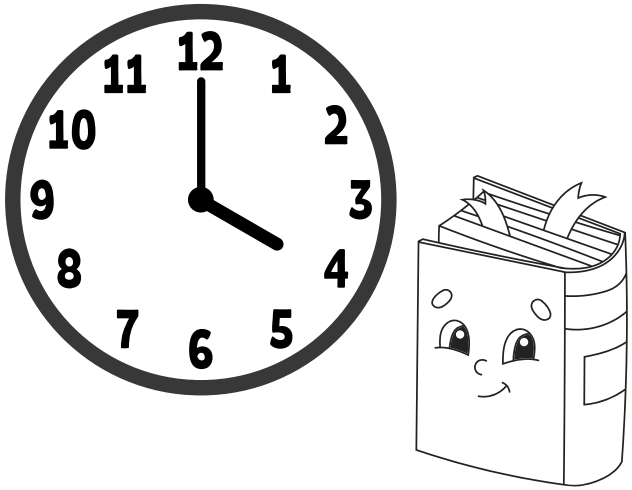

What time is it?

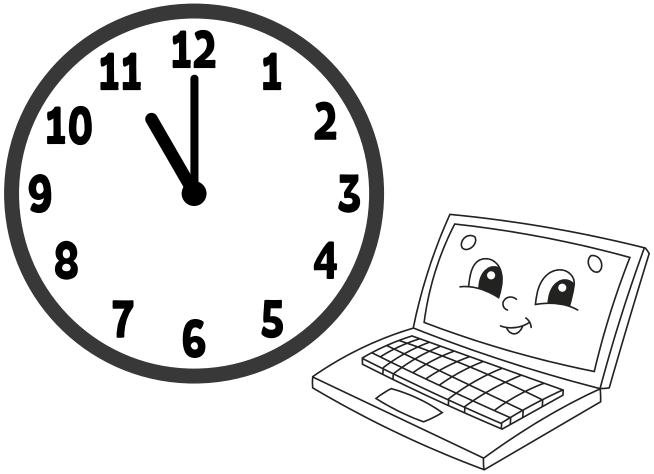

W. What time is it?

X.

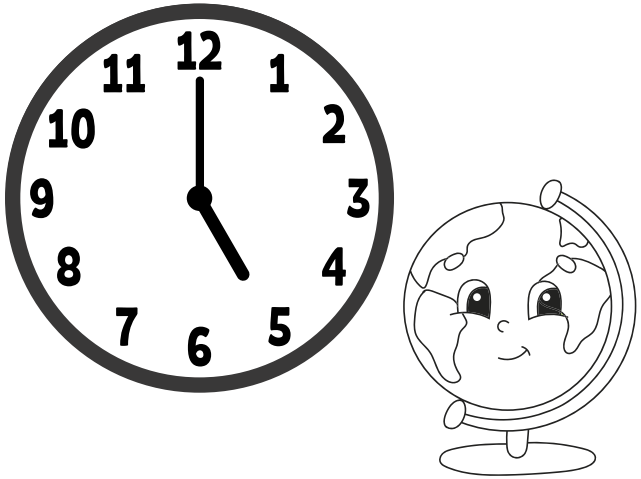

What time is it?

Telling Time To The Hour

Name_____

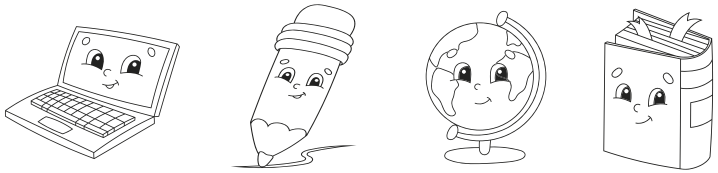

A. **2:00**	B. **10:00**	C. **6:00**	D. **8:00**	E. **1:00**	F. **4:00**
G. **7:00**	H. **2:00**	I. **9:00**	J. **1:00**	K. **3:00**	L. **6:00**
M. **11:00**	N. **5:00**	O. **10:00**	P. **12:00**	Q. **12:00**	R. **9:00**
S. **8:00**	T. **3:00**	U. **7:00**	V. **4:00**	W. **11:00**	X. **5:00**

Telling Time To The Hour

Name_____

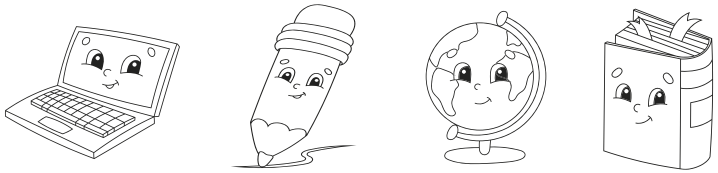

A.	B.	C.	D.	E.	F.
G.	H.	I.	J.	K.	L.
M.	N.	O.	P.	Q.	R.
S.	T.	U.	V.	W.	X.

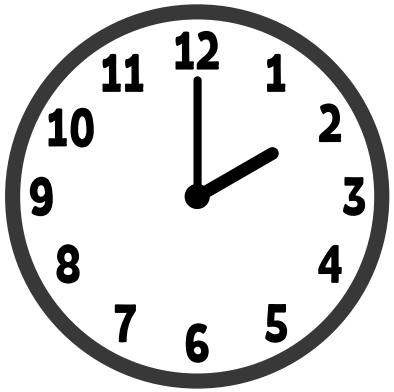

A. What time is it?

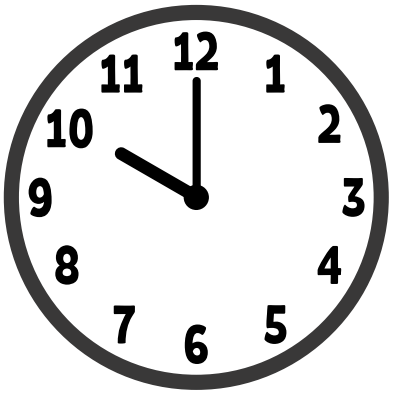

B. What time is it?

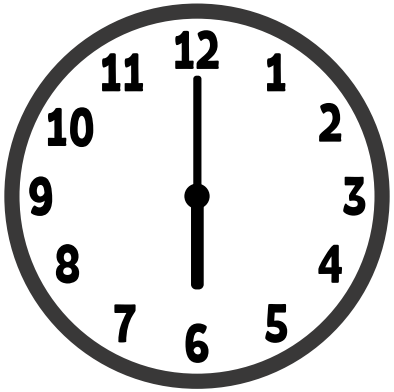

C. What time is it?

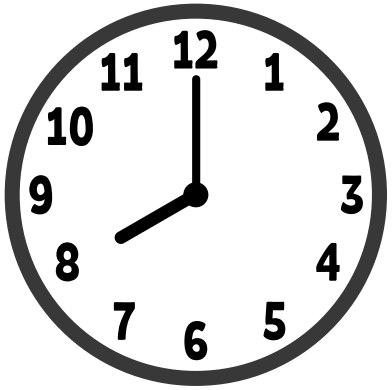

D. What time is it?

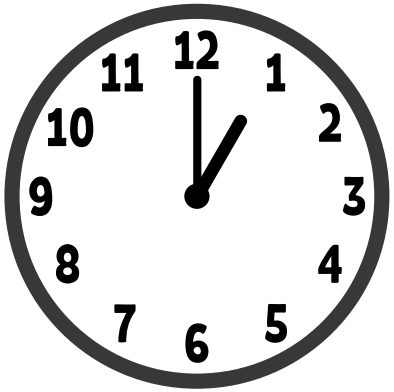

E. What time is it?

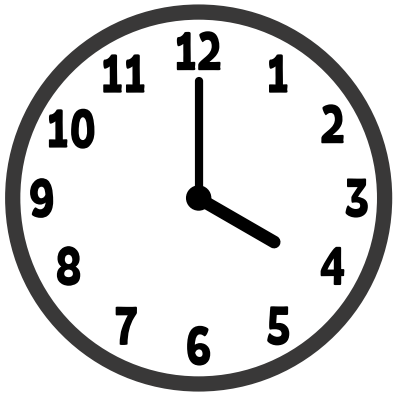

F. What time is it?

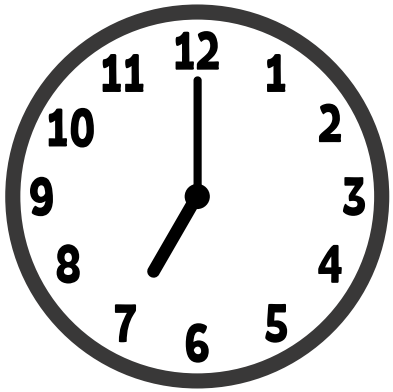

G. What time is it?

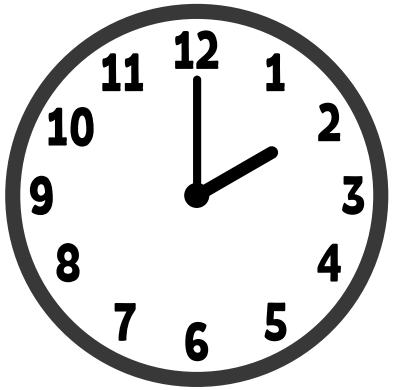

H. What time is it?

I.

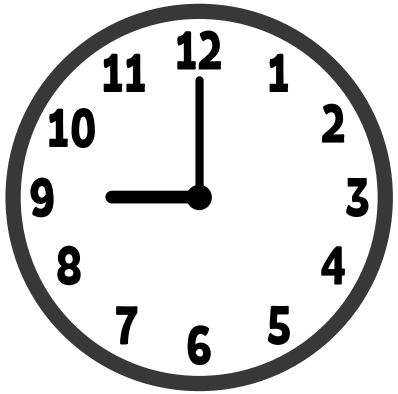

What time is it?

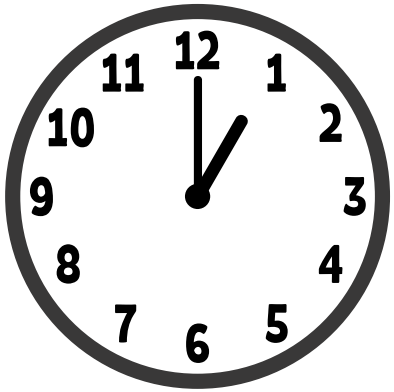

J. What time is it?

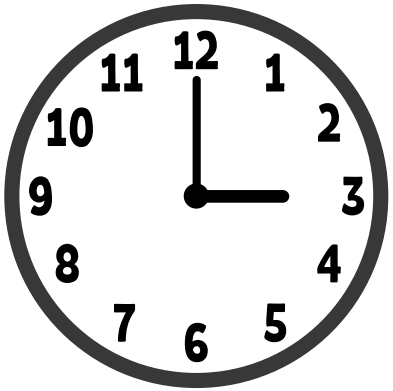

K. What time is it?

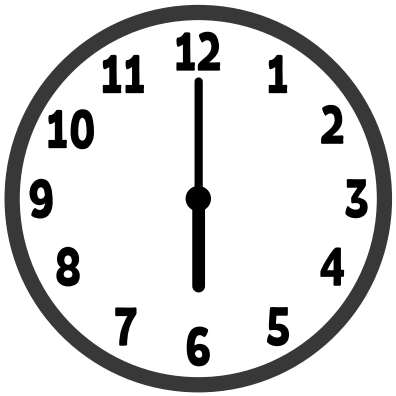

L. What time is it?

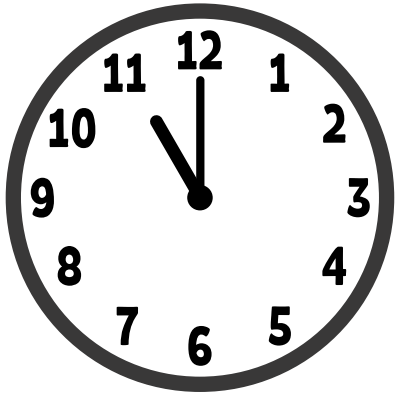

M. What time is it?

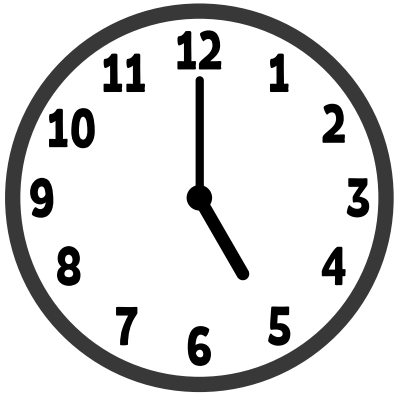

N. What time is it?

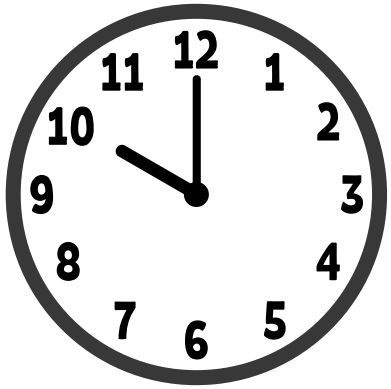

O. What time is it?

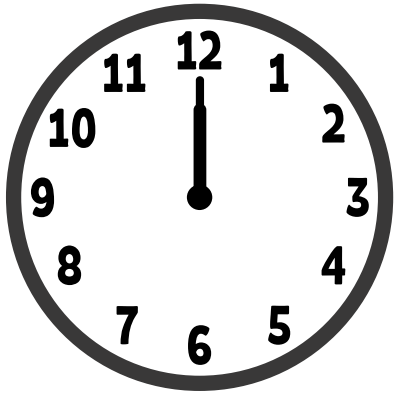

P. What time is it?

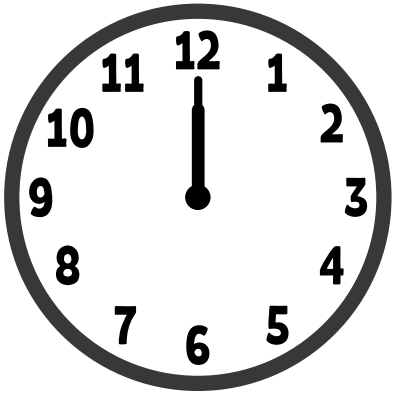

Q. What time is it?

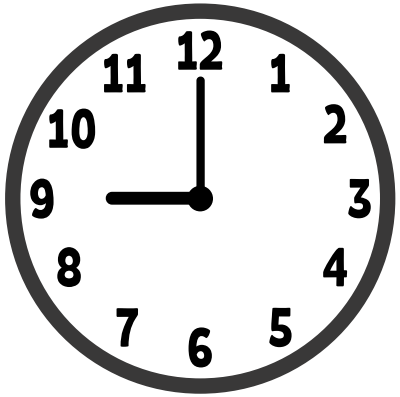

R. What time is it?

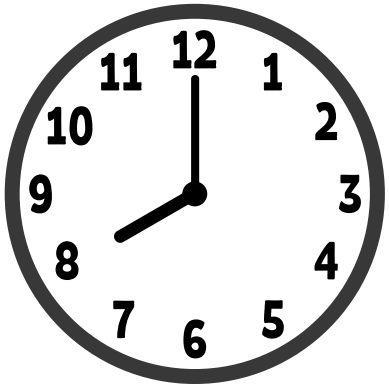

S. What time is it?

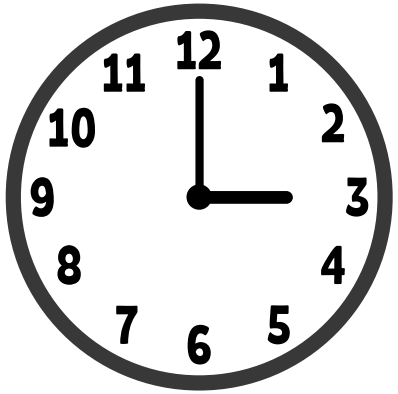

T. What time is it?

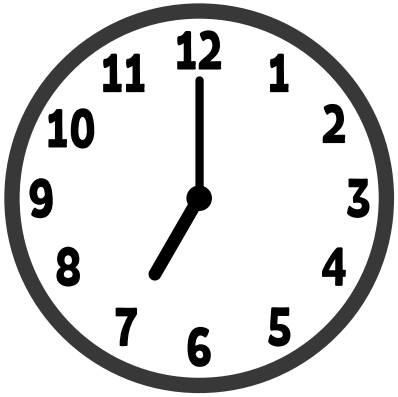

U. What time is it?

V.

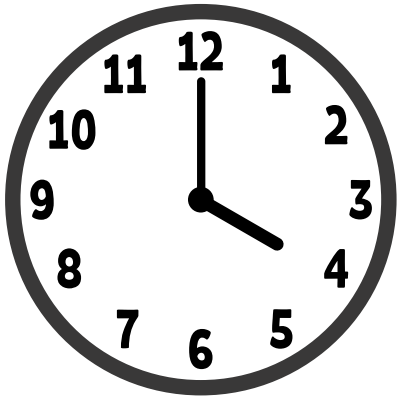

What time is it?

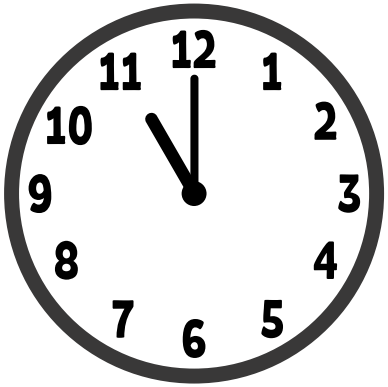

W. What time is it?

X.

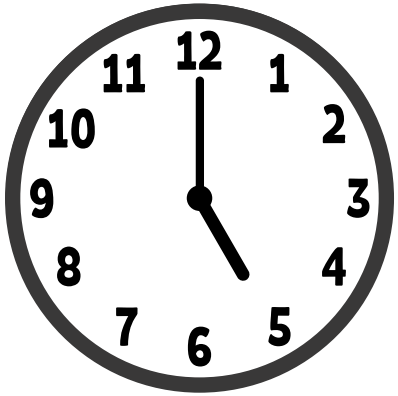

What time is it?

Telling Time To The Hour

Name_____

A. 2:00	B. 10:00	C. 6:00	D. 8:00	E. 1:00	F. 4:00
G. 7:00	H. 2:00	I. 9:00	J. 1:00	K. 3:00	L. 6:00
M. 11:00	N. 5:00	O. 10:00	P. 12:00	Q. 12:00	R. 9:00
S. 8:00	T. 3:00	U. 7:00	V. 4:00	W. 11:00	X. 5:00

Telling Time To The Hour

Name_____

A.	B.	C.	D.	E.	F.
G.	H.	I.	J.	K.	L.
M.	N.	O.	P.	Q.	R.
S.	T.	U.	V.	W.	X.